Actividad #2.1

Fórmula de Distancia entre dos puntos

1) Distancia Paralela al eje “X”:

Formula:	
_____	
_____	
_____	

2) Distancia Paralela al eje “Y”:

Formula:	
_____	
_____	
_____	

3) Distancia en Diagonal:

Formula:	
_____ _____ _____	